VTS EXAMINATION 2016-17 (FINAL)

Class : III **QUESTION PAPER**

3

Score : 200

Register No : ☐☐☐☐☐☐ **Time : 2 hrs**

General Instructions

1. Candidates are supplied with an OMR Answer Sheet.
2. Answer the questions in the OMR Sheet by shading the appropriate bubble.
3. Shade the bubbles with black ball point pen.
4. Each question carries four marks.
5. Use the space provided in the last page for rough work.

Read the passage and answer the questions from 1 to 4

Do you know who invented the light bulb? It was Thomas Alva Edison. When he was born, almost two centuries ago, life was very different from what it is now. There was no light after sunset. People used to light oil lamps, lanterns, flickering candles and gas lights. These produced dim light. There was nothing to do soon after it got dark.

In the day time, people exchanged news by writing letters. One had to go from one place to another to talk to others because there were no telephones. There were no electric machines to make some of the difficult jobs easy. These were all done by hand. People entertained themselves by talking, playing games, reading, singing and dancing.

1. Who invented the light bulb ?

   A. Edison B. Einstein

   C. Graham Bell D. C.V. Raman

2. How did people exchange news?

   A. By writing letters B. By calling over phones

   C. By sending messages D. None of these

3. People had to go from one place to another to talk to others beacause……

   A. There were no machines B. There were no lights

   C. There were no telephones D. There were no computers

4. The word from the passage which means ‘found out something new’ is …….

   A. Exchanged B. Invented

   C. Produced D. Entertained

Fill in the blanks suitably using given options

5. I ……. my uncle yesterday.

A. Visits B. Visit

C. Visited D. Visiting

6. They ……. done the work

A. Have B. Has

C. Are D. Were

7. Anu is a good student, …….?

A. Are she B. Isn't she

C. Aren't she D. Is she

8. She ……. her new dress today.

A. Put out B. Put on

C. Put off D. Put aside

Choose the correct synonym for the underlined word.

9. The old man is very <u>tired</u>.

A. Weak B. Active

C. Strong D. Energetic

10. Pick out the corretly spelt word

A. Celabrate B. Celebrate

C. Calebrate D. Celebrat

11. What will be the next number ?

1, 2, 4, 7, 11, ...

A. 13 B. 15

C. 16 D. 17

12. The time 2 hours before 11:40 was .....

A. 11:00 B. 9:00

C. 9:40 D. 1:40

13. How many corners does a circle have ?

A. 0 B. 1

C. 3 D. 4

14. The cost of 5 pens are ₹ 40. What is the cost of one pen ?

A. 5 B. 8

C. 10 D. 15

15. Which of the following is the largest number ?

A. 99909 B. 90999

C. 99990 D. 99099

16. Which one among the following you can eat without cooking ?

A. Chappati B. Dosa

C. Rice D. Watermelon

17. Wolf howls, goat .....

A. Bleats B. Moos

C. Mews D. Roars

18. 'Slow and steady is my pace, I always win when there is a race'. Who am I ?

A. Frog B. Rabbit

C. Tortoise D. Crocodile

19. A vehicle which runs without petrol …….

A. Auto-rikshaw B. Scooter

C. Bus D. Bicycle

20. What does PIN stand for?

A. Postal Indian Number
B. Postal Index Number
C. Postal Individual Number
D. Postal Increasing Number

21. Who declared Kerala as the 'first digital state in India' ?

A. Pranab Mukherjee
B. Narendra Modi
C. Manmohan Singh
D. A.P.J. Abdul Kalam

22. The Malayalam film which won State Award 2016 is,

A. Ennu Ninte Moideen
B. Bahubali
C. Ozhivu Divasathe Kali
D. Charlie

23. Name the Chief Minister who implemented the project 'Sutharya Keralam'

A. Oommen Chandy
B. K. Karunakaran
C. E.K. Nayanar
D. None of these

24. The first Malayalee Governor of Kerala

A. P. Sathasivam
B. V. Viswanathan
C. R.L. Bhatia
D. None

25. The single emergency number for India is

A. 100
B. 101
C. 112
D. 102

26. 'Aligarh Movement' is associated with …….

A. Muhammed Ali Jinnah
B. Muhammed Iqbal
C. Agakhan
D. Sir Sayyid Ahammed Khan

27. Which among the following association is related to Dayananda Saraswati ?

A. Brahma Samaj
B. Sikh Sabha
C. Arya Samaj
D. Young Bengal Movement

28. The first Indian musician to receive the Bharat Ratna Award was ……

A. Latha Mankeshkar B. M.S. Subbulakshmi

C. D.K. Pattammal D. Mallika Sarabhai

29. Mohandas Karamchand Gandhi was called as 'Mahatma' by

A. Bal Gangadhar Tilak B. Motilal Nehru

C. Jawaharlal Nehru D. Rabindranath Tagore

30. Who wrote the famous slogan 'Inquilab Zindabad'?

A. Muhammed Iqbal B. Gandhiji

C. Subhash Chandra Bose D. Bhagat Singh

31. Which among the following is the capital of Manipur ?

A. Jaipur B. Panaji

C. Imphal D. Patna

32. Which among the following is the second largest dome in the world ?

A. St. Basilica B. Gol Gumbad

C. Humayun Tomb D. None of these

33. Ashoka pillar is located in

A. Delhi B. Agra

C. Allahabad D. Lucknow

34. The Indian athlete, who got the most number of medals in Asian Games is,

A. Karnam Malleswari B. P.T. Usha

C. M.D. Valsamma D. Anju Bobby George

35. The scientist who discovered that plants have life

A. Gregor Mendel B. Robert Hooke

C. William Harvey D. J.C. Bose

36. Love:Friend::Hate: ?

A. Hatred B. Brother

C. Enemy D. Companion

37. A class of boys stands in a single line .One boy is 17th in order from both the ends. How many boys are there in the class ?

A. 34 B. 33

C. 35 D. 17

38. 4, 14, 24, 34, 44, ?

A. 55 B. 54

C. 74 D. 56

39. A man walks 6km south, turns left and walks 4km. In which direction is he now walking ?

A. West B. East

C. North D. South

Direction (Q:Nos 40-44): Which of the answer figure is exactly the mirror image of the given figure , when the mirror is placed on the line AB ?

40.

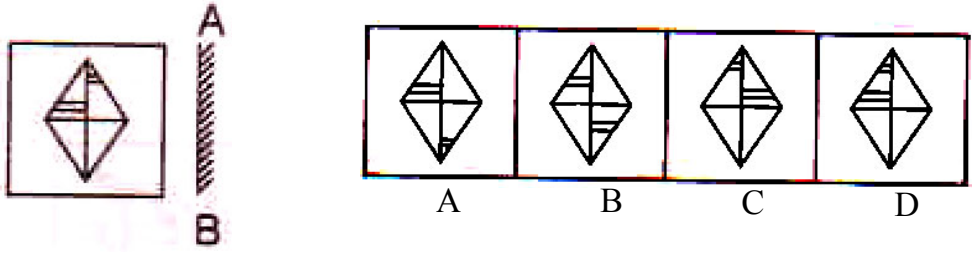

41.

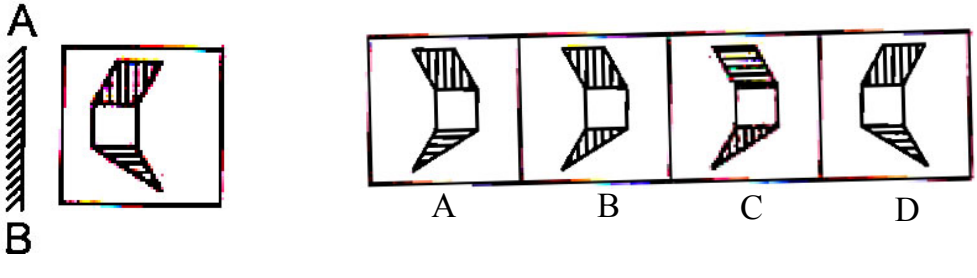

42. 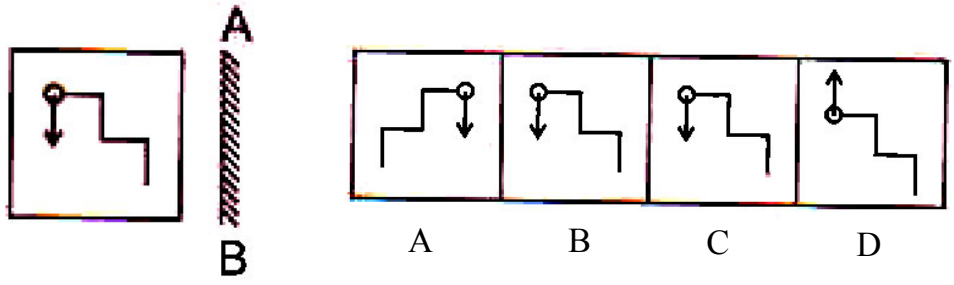

43. 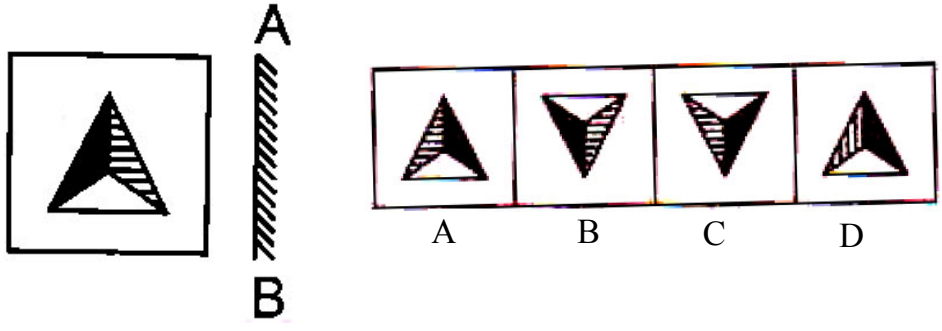

44. 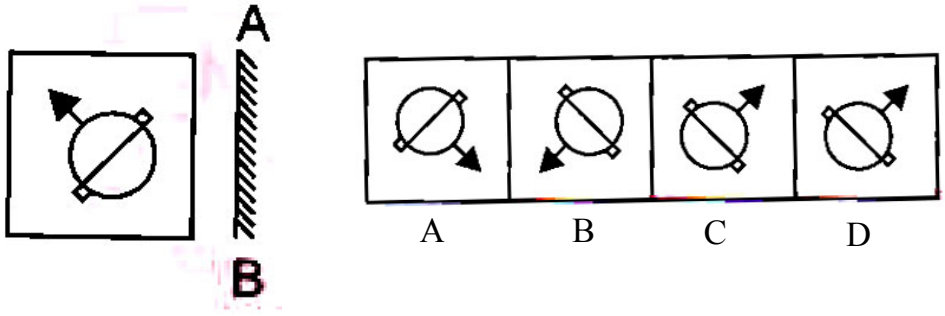

Direction (45-50): In each of the following questions ,group the given figures into different classes on the basis of their orientation, shape etc.

45. 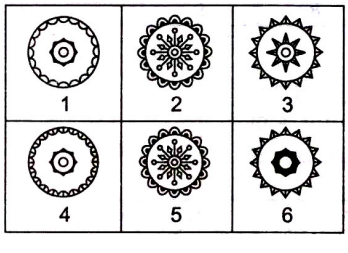

A. (3,6) B. (1,4)
C. (2,4) D. (2,5)

46. 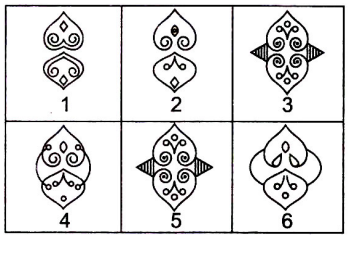

A. (1,3) B. (3,4)
C. (3,5) D. (4,6)

47. 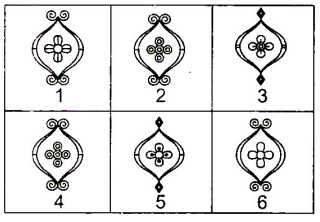

A. (1,3) B. (4,6)
C. (2,4) D. (3,5)

48. 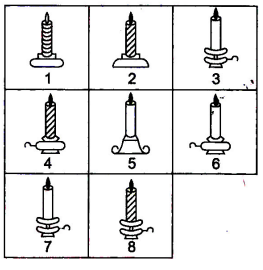

A. (6,7) B. (3,6)
C. (3,7) D. (4,8)

49. 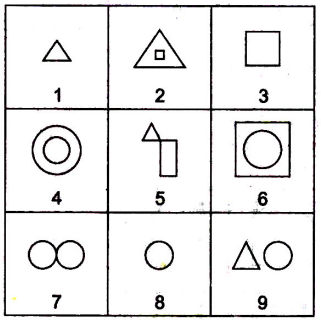

A. (9,7,3) B. (4,3,2)
C. (1,3,8) D. (7,1,3)

50. 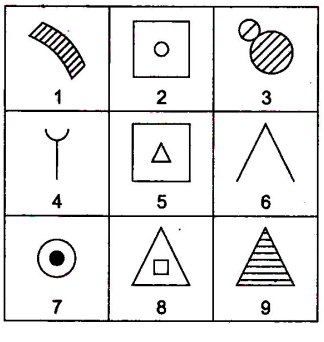

A. (1,2,3) B. (4,5,6)
C. (2,5,8) D. (7,8,9)

Space for rough works