VTS EXAMINATION 2016 - 17

Class : II **PRELIMINARY QUESTION PAPER**

2

Score : 200
Time : 2 hrs

Register No : ☐☐☐☐☐☐

General Instructions

1. Candidates are supplied with an OMR Answer Sheet.
2. Answer the questions in the OMR Sheet by shading the appropriate bubble.
3. Shade the bubbles with pencil.
4. Each question carries four marks.
5. Use the space provided in the last page for rough work.

I. Read the following passage carefully and answer the questions that follow.

Arjun lives in Ravli village. He is a weaver. He makes cloth on a loom. He makes beautiful blankets and colourful sarees. He likes to make colourful designs. It takes a long time to weave a saree. Arjun has a brother. His name is Ram. He works in Badohi village. He weaves carpets. Both of them work very hard. They sell their blankets, sarees and carpets in the market and people like them very much.

1. Arjun lives in ……. village

   A. Motra B. Badohi C. Ravli D. Manali

2. Arjun and Ram weave ……..

   A. Sarees B. Blankets C. Carpets D. All of these

3. Ram works as a ……

   A. Mason B. Carpenter C. Weaver D. Goldsmith

4. Pick out the antonym of the word 'buy' from the passage

   A. Hard B. Like C. Make D. Sell

5.

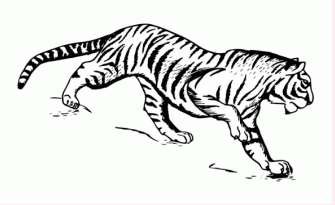

Tiger is …… wild animal.

   A. An B. A C. The D. No article

6.

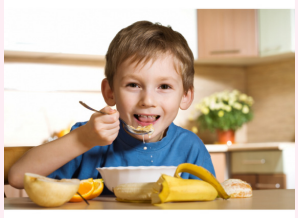

I had my dinner …….. eight o clock.

A. In B. On C. At D. To

7.

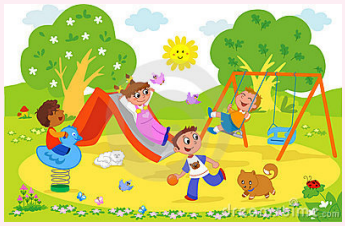

The children are in the park. .....…….are playing

A. He B. Her C. It D. They

8. Tea is hot, but ice-cream is ……

A. Bitter B. Sweet C. Cold D. Heat

9. Identify the correctly spelt word

A. Tortoisa B. Tortoies C. Tertoise D. Tortoise

10. The synonym of the word ‘flash’ is ……

A. Show B. Hide C. Remember D. Forget

11.

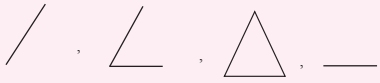

Complete the series.

A. 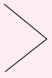 B. 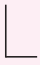 C. 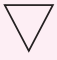 D. 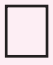

12. Write the next number.

15 , 18 , 24 , 33 , ...

A. 40 B. 38 C. 45 D. 39

13. How many tens are there in 99 ?

A. 99 B. 9 C. 10 D. 11

14. Find the missing number.

If 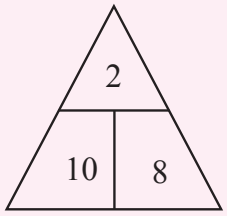

, then 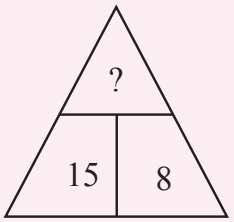

A. 8 B. 2 C. 7 D. 10

15. One kilogram orange costs 25 rupees. What is the cost of 4 kilograms of orange ?

A. 29 B. 21 C. 100 D. 125

16. There are internal and external organs in our body……. is an internal organ.

A. 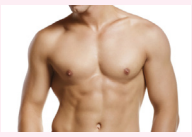 Chest

B. 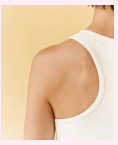 Shoulder

C. 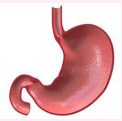 Stomach

D. 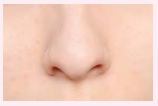 Nose

17. Which of the following is a good manner?

A. John often tells lies

B. Meettu covers her nose while sneezing

C. Mahesh spits in public places

D. Roy puts waste papers in classroom

18. Where does the Prime Minister hoist the National Flag on Independence Day ?

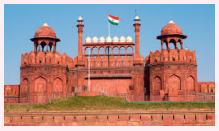
A. Red Fort

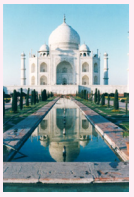
B. Taj Mahal

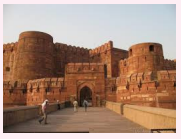
C. Agra Fort

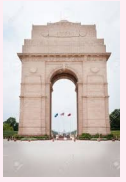
D. India Gate

19. 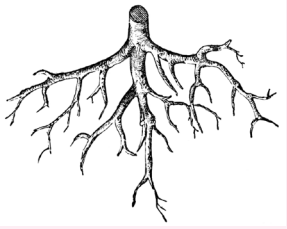

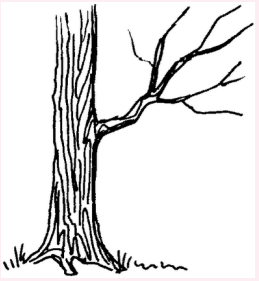

Root

……?

A. Stem B. Branch C. Leaf D. Flower

20. Find the odd one

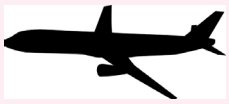
A. Aeroplane

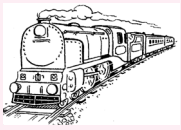
B. Train

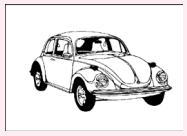
C. Car

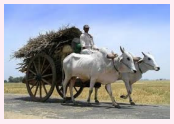
D. Bullock Cart

21. Olympics 2016 was held in

A. Greece B. Argentina C. Brazil D. China

22. Identify the given logo. 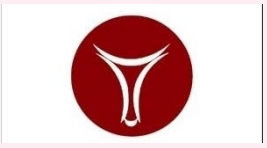

A. Milma B. KILA C. BHEL D. State Bank of India

23. Horse lives in ..... 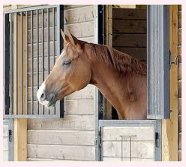

A. Shelter B. Kennel C. Den D. Stable

24. ISI is an intelligence agency of which country ?

A. Pakistan B. Afghanistan C. India D. Myanmar

25. Which of the following is closely related to a Panchayath ?

A. Ward Member B. President C. Prime Minister D. Governor

26. Who is the head of the bank where we deposit money ? 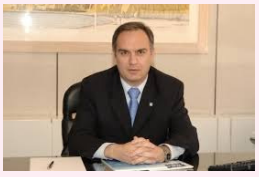

A. Manager B. Clerk C. Attender D. Security Officer

27. Gurudwara is the place of wordship of ..... 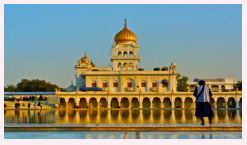

A. Hindus B. Muslims C. Christians D. Sikhs

28. 'Sunday School' is related to .....

A. Christians B. Muslims C. Budhists D. Sikhs

29. Who was the first president of Indian National Congress ?

A. A.O. Hume B. W.C. Banerjee C. Jawaharlal Nehru D. Mahatma Gandhi

30.

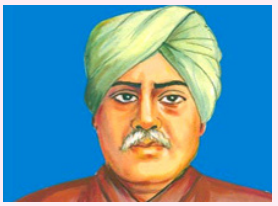

Who is known as 'Lion of Punjab' ?

A. Lala Lajpat Rai B. Bal Gangadhar Tilak

C. Sardar Vallabhbai Patel D. Jawaharlal Nehru

31. Which of the following is known as 'Flying Fox' ?

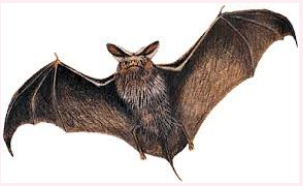

A. Bat

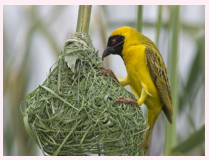

B. Weaver-bird

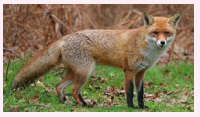

C. Wild fox

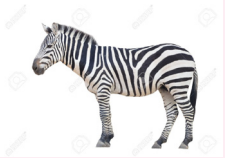

D. Zebra

32. Who invented telegraph ?

A. John L Baird B. Alexander Fleming C. Rene Elneff D. Alexander G. Bell

33. Which is the capital city shared by two states ?

A. Chandigarh B. Panaji C. Dispur D. Ahamedabad

34.

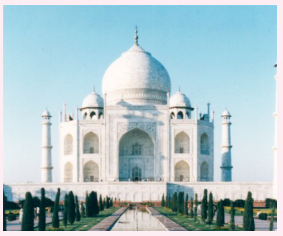

Taj Mahal is situated at .....

A. Agra B. Pune C. Hyderabad D. Mumbai

35. Name the monument built in memory of the eradication of Plague.

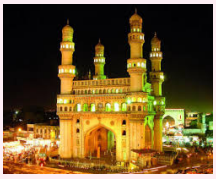

A. Charminar

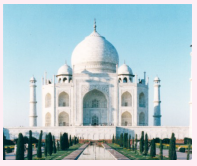

B. Taj Mahal

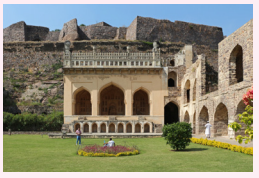

C. Golkonda Fort

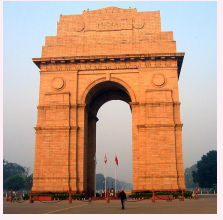

D. India Gate

36. Circle:Arc::Square:?

A. Line B. Triangle C. Sphere D. Rectangle

37. Fahmi ranked 17th from the top and 31st from the bottom.

How many students are there in the class ?

A. 47 B. 48 C. 49 D. 38

38. 2,4,6,8,?

A. 10 B. 9 C. 11 D. 7

39. Ashiq is going Eastward .He turns right , and moves some distance.

In which direction is now Ashiq going ?

A. South B. North C. West D. East

Direction (40-47) In each of the following questions,find out the answer figure which complete the problem figure matrix.

40.

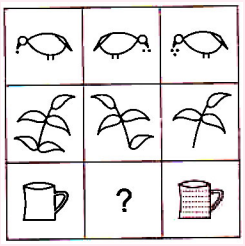

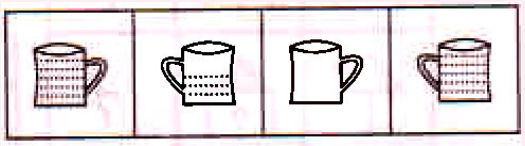

A B C D

41.

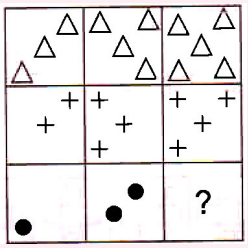

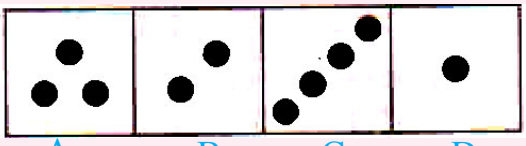

A B C D

42.

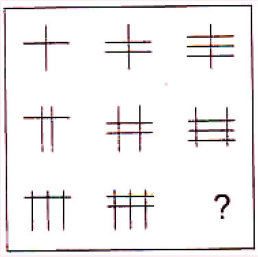

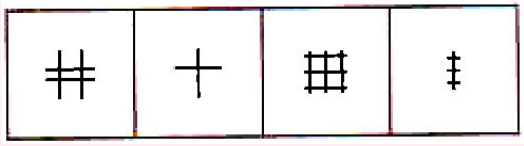

A B C D

43. 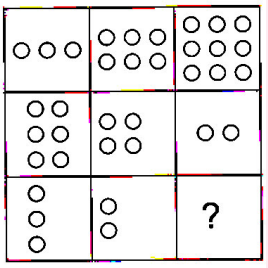

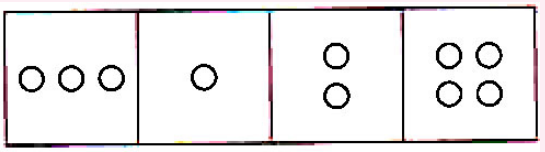

A B C D

44. 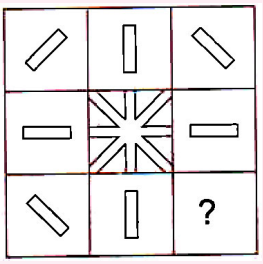

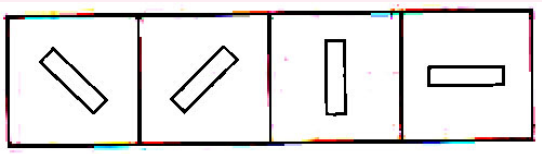

A B C D

45. 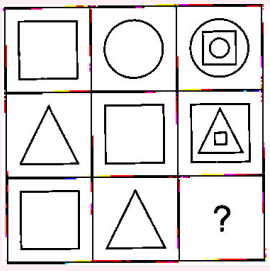

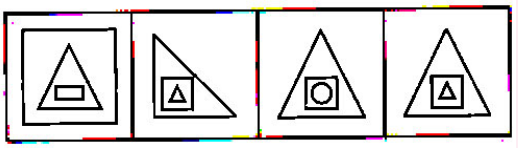

A B C D

46. 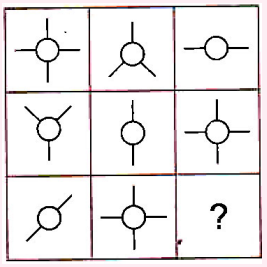

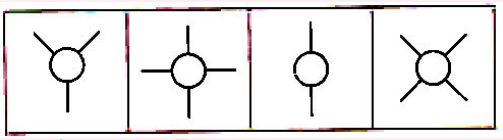

A B C D

47. 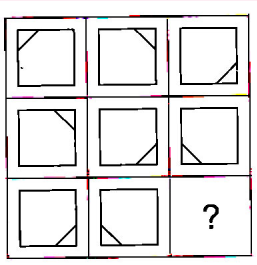

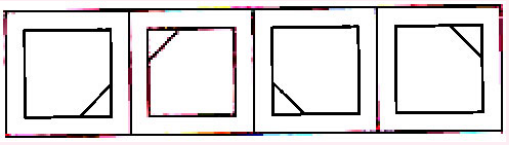

A B C D

48.

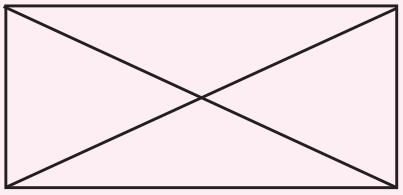

Count the number of triangles

A. 4 B. 6 C. 8 D. 9

49.

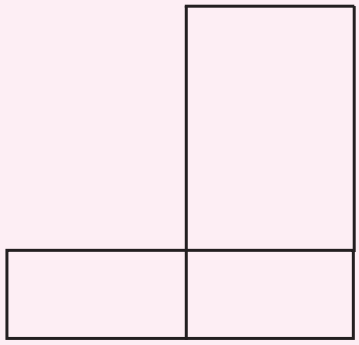

Count the number of rectangles

A. 4 B. 5 C. 3 D. 1

50.

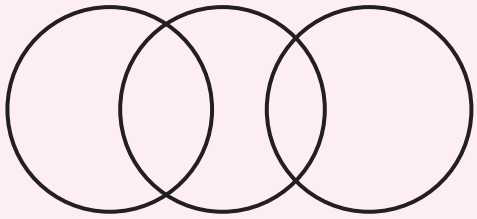

Count the number of circles

A. 1 B. 2 C. 3 D. 4

Space for rough works