VTS EXAMINATION 2016-17

Class : I **PRELIMINARY QUESTION PAPER**

1

Register No : ☐☐☐☐☐☐

Score : 200
Time : 2 hrs

General Instructions

1. Candidates are supplied with an OMR Answer Sheet.
2. Answer the questions in the OMR Sheet by shading the appropriate bubble.
3. Shade the bubbles with pencil.
4. Each question carries four marks.
5. Use the space provided in the last page for rough work.

I. Read the following passage and answer the questions

Lion is the king of forest. They are big and strong. Lions weigh 400 pounds and stand 4 feet tall. If you feel the hair on its face, it is soft. You can find a lion in Africa. They can live for 15 years in the wild. They like to sleep in the grass at night. Lions eat meat of animals such as Zebras, Giraffe and buffalo. Lions live in groups called prides, with about 15 other lions. Would you like to have a lion as a pet ?

1. The lion is the king of ……..

   A. Africa B. Jungle

   C. Forest D. Wild

2. Lions are big and strong. They weigh …… pounds

   A. 4 B. 40

   C. 14 D. 400

3. Lions eat meat of animals such as ……

   A. Grass B. Fruits

   C. Burgers D. Zebra, Giraffe and Buffalo

4. Lions live in groups called ……..

   A. Herds B. Prides

   C. Flocks D. Schools

5. There is ……. tiger in the forest

A. The B. Any

C. An D. A

6. This is my book. …. has colourful pictures.

A. They B. It

C. Her D. She

7. The boy is sitting …… the table. 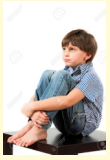

A. In B. With

C. On D. Under

8. Find out the word with correct spelling

A. Brakefast B. Breakfast

C. Braekfast D. Breakfaest

9. Find out the word which has the meaning 'good looking'.

A. Small B. Delicious

C. Pretty D. Sweet

10. Use the antonym of underlined word. Ramu is very <u>rich</u>,

but his brother is very……

A. Wealthy B. Poor

C. Bad D. Happy

11. 3 + 2 = ...

A. 5 B. 4

C. 6 D. 7

12.

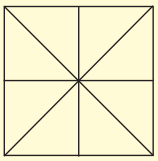

How many squares are there in this figure ?

A. 1 B. 4

C. 5 D. 3

13.

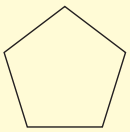

How many sides are there in this shape ?

A. 3 B. 5

C. 4 D. 1

14.

Favourite Items	Sweets	Biscuit	Chocolate	Ice Cream
No. of Children	13	11	17	19

Which is the most favourite item ?

A. Chocolate B. Ice Cream

C. Biscuit D. Sweets

15. Rahul has 9 sweets. Rema has 8 sweets more than Rahul has.

How many sweets does Rema have ?

A. 16 B. 17

C. 15 D. 14

16. Mr. Rajan is my cousin's father. He is my ……..

A. Nephew B. Father

C. Uncle D. Brother

17. Find the odd one

A. 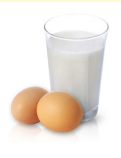

Milk and Egg

B. 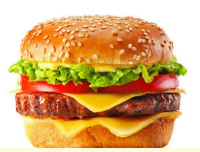

Burger

C. 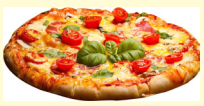

Pizza

D. 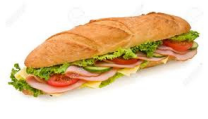

Sandwich

18. I taste with my ……

A. 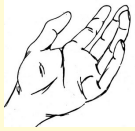
Hand

B. 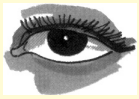
Eye

C. 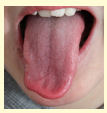
Tongue

D. 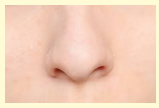
Nose

19. For which part of our body do we use this 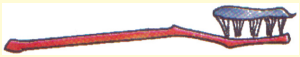 ?

A. 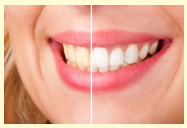
Tooth

B. 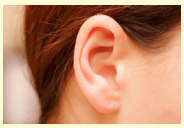
Ear

C. 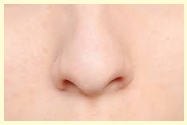
Nose

D. 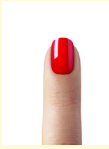
Nail

20. The major part of the earth is ……

A. Plants B. Hills

C. Animal D. Water

21. Who is the present Governor of Kerala ? 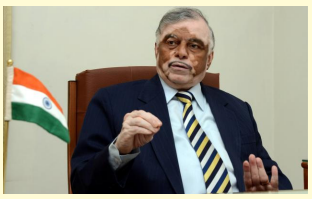

A. P. Sadasivam B. V.S. Achuthanandan

C. R. Chidambaram D. Sheila Dikshit

22. Name the famous film actor and singer who died recently 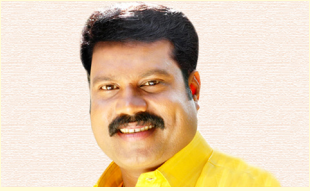

A. Murali B. Bharat Gopi

C. Tilakan D. Kalabhavan Mani

23.

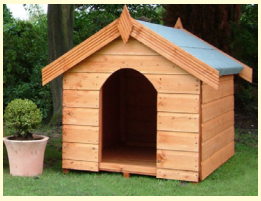

Dogs live in a .....

A. Kennel B. Stable

C. Shed D. Den

24. I live in Chennai. I speak ..... to people in Chennai.

A. Malayalam B. Telugu

C. Kannada D. Tamil

25.

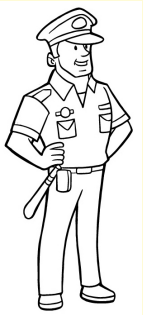

Who maintains peace and order ?

A. Postman B. Policeman

C. Spiderman D. Teacher

26.

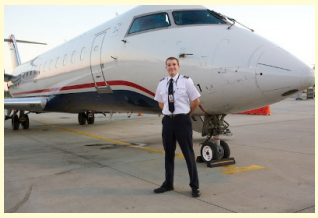

Who flies an Aeroplane ?

A. Driver B. Pilot

C. Conductor D. Captain

27.

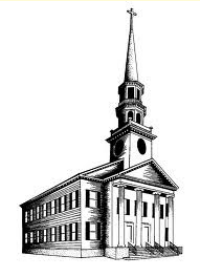

The place of worship of Christian

A. Mosque B. Church

C. Temple D. Gurudwara

28.

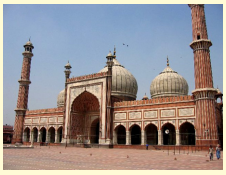

Name the largest mosque in India.

A. Delhi Juma Masjid B. Cheraman Mosque

C. Miskal Mosque D. None of these

29.

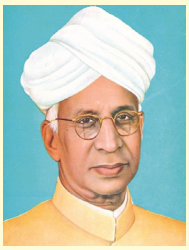

Who's birthday is observed as Teachers' Day ?

A. Jawaharlal Nehru B. Tagore

C. Gandhiji D. Dr. S. Radhakrishnan

30.

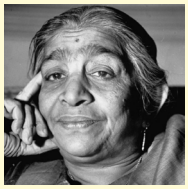

Who is known as the 'Nightingale of India' ?

A. Indira Gandhi B. Sarojini Naidu

C. Captain Laxmi D. Rani Laxmibai

31. Which of the following has a fur coat ?

A. Bear B. Frog

C. Rat D. Lizard

32. Which animal is known as the 'Ship of the Desert' ?

A. Kangaroo B. Camel

C. Lion D. Elephant

33. Telangana is a newly formed state in India. Which is its capital ?

A. Mumbai B. Hyderabad

C. Bhubaneswar D. Kolkatta

34. Victoria Memorial is situated in .....

A. Madhya Pradesh B. W. Bengal

C. Maharashtra D. Bihar

35. Rajghat is the Samadhi of 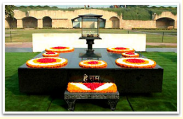

A. Nehru B. Indira Gandhi

C. Rajiv Gandhi D.Mahatma Gandhi

36. Apple:Fruit::Potato: ?

A. Flower B. Fruit

C. Sweet D. Root

37. Kiran is ranked 13th from the top and 47th from the bottom.

How many students are there in the class ?

A. 60 B. 59

C. 61 D. 50

38. 5,8,11,14,17,?

A. 20 B. 21

C. 19 D. 118

39. Find out the odd

A. Knife B. Scissors

C. Axe D. Hammer

40. Find out the odd

A. Apple B. Orange

C. Potato D. Guava

41. 15,25,35,45,?

A. 55 B. 50

C. 5 D. 65

42. 2,4,6,8,?

A. 12 B. 10

C. 9 D. 11

43. 50,60,70,?

A. 80 B. 90

C. 100 D. 70

44. A,C,E,G,I,?

A. K B. J

C. L D. H

45. A,B,C,D,?

A. E B. C

C. F D. M

46. If + = – , – = + ,then 8+4–2 = ?

A. 10 B. 6

C. 8 D. 12

47. Find out the odd

A. 4 B. 8

C. 6 D. 7

48.

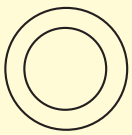

Count the number of circles.

A. 1 B. 2

C. 3 D. 4

49 . Mirror image of H ?

A. H B. 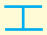

C. 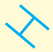 D. 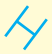

50. 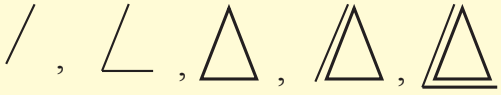 ?

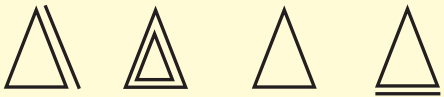

A B C D

Space for rough works